Problems using time

Write the answer in the box.

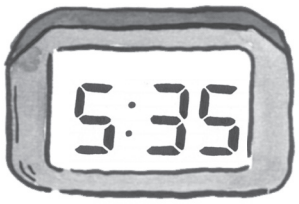

What time will it be in 15 minutes?

5:50

Write the answer in the box.

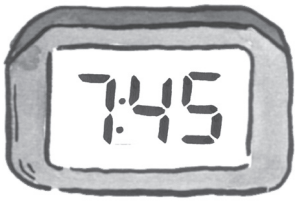

What time will it be in 45 minutes?

What time was it 2 hours ago?

What time was it ten minutes ago?

Write the answer in the box.

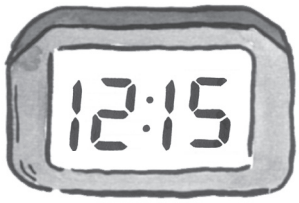

What time will it be in half an hour?

What time will it be in 45 minutes?

What time was it half an hour ago?

Write the answer in the box.

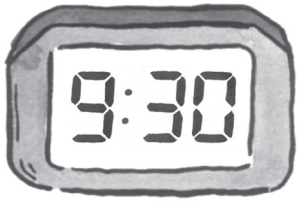

What time was it half an hour ago?

How many hours until 12:30?

What time was it 45 minutes ago?

© DK Publishing [2010]

Problems using time

Write the answer in the box.

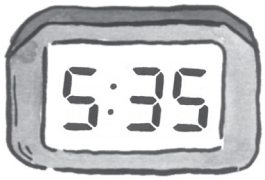

What time will it be in 15 minutes?

5:50

Write the answer in the box.

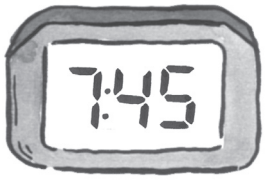

What time will it be in 45 minutes?

8:30

What time was it 2 hours ago?

5:45

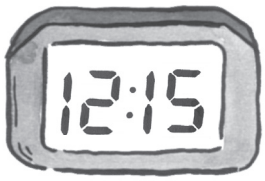

What time was it ten minutes ago?

7:35

Write the answer in the box.

What time will it be in half an hour?

12:45

What time will it be in 45 minutes?

1:00

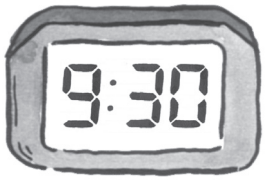

What time was it half an hour ago?

11:45

Write the answer in the box.

What time was it half an hour ago?

9:00

How many hours until 12:30?

3 hours

What time was it 45 minutes ago?

8:45

When regrouping in addition problems involving time, children should avoid using decimal regrouping and must understand that 60 minutes (not 100 minutes) is added as 1 hour.

© DK Publishing [2010]