Multiplying by 2

Write the problems.

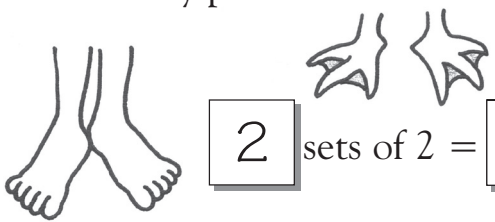

How many pairs of feet?

2 sets of 2 = 4

2 x 2 = 4

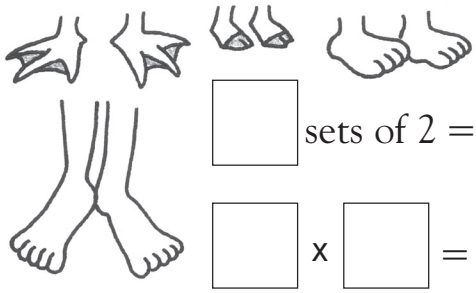

How many pairs of feet?

sets of 2 =

x =

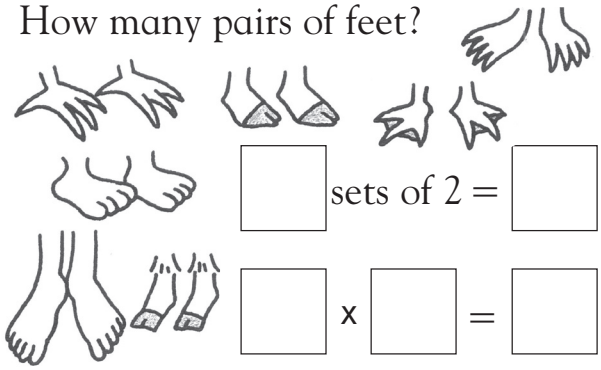

How many pairs of feet?

sets of 2 =

x =

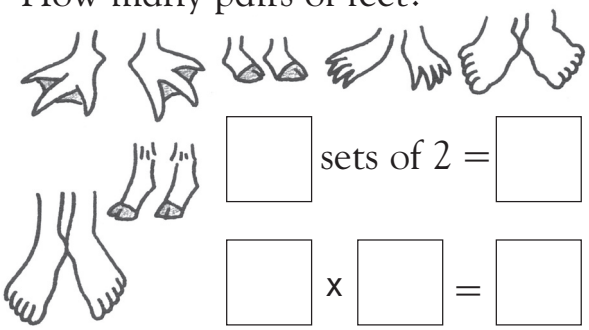

How many pairs of feet?

sets of 2 =

x =

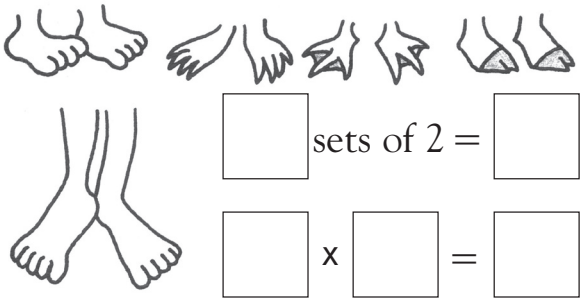

How many pairs of feet?

sets of 2 =

x =

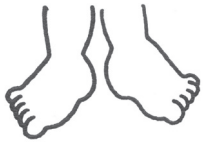

How many pairs of feet?

set of 2 =

x =

Draw different pictures to go with these problems.

8 x 2 = 16

10 x 2 = 20

© DK Publishing [2010]

Multiplying by 2

Write the problems.

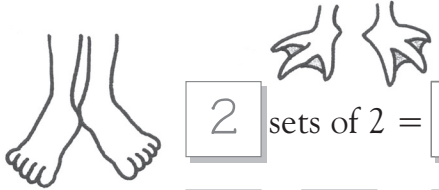

How many pairs of feet?

2 sets of 2 = 4

2 x 2 = 4

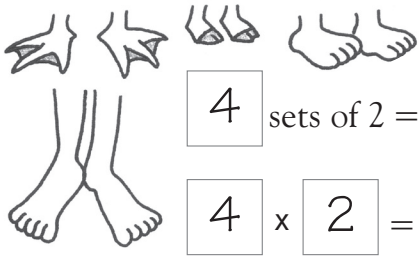

How many pairs of feet?

4 sets of 2 = 8

4 x 2 = 8

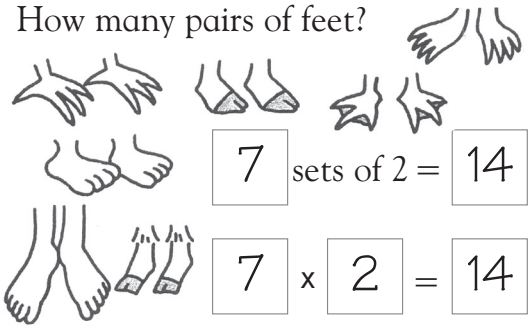

How many pairs of feet?

7 sets of 2 = 14

7 x 2 = 14

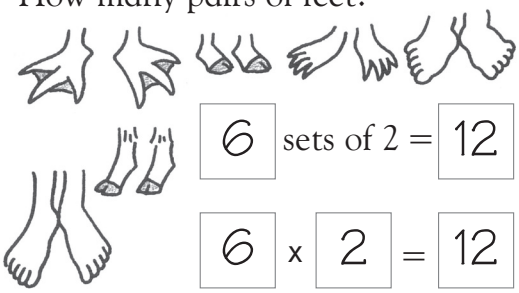

How many pairs of feet?

6 sets of 2 = 12

6 x 2 = 12

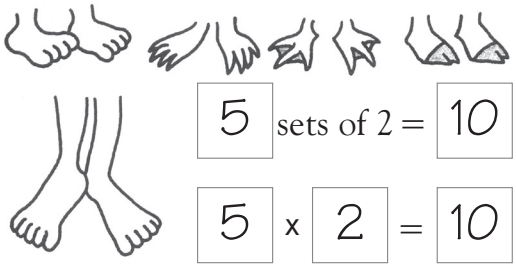

How many pairs of feet?

5 sets of 2 = 10

5 x 2 = 10

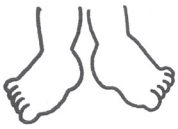

How many pairs of feet?

1 set of 2 = 2

1 x 2 = 2

Draw different pictures to go with these problems.

Child's drawing

8 x 2 = 16

Child's drawing

10 x 2 = 20

© DK Publishing [2010]